


NOVEMBER DAILY math journal



1st

November
by: _____

November
by: _____

Fill in the chart.

Fill in the chart.

Create a bar graph from the chart on page 1.

graph from page 1.

Find the difference.

12	14	8	10
-4	-3	-3	-7

Find the difference.

12	11
-4	=

True or False? correct answer

Income means you get money as a gift.
True False


Income means you get money for doing a job.
True False

Count by 5s.

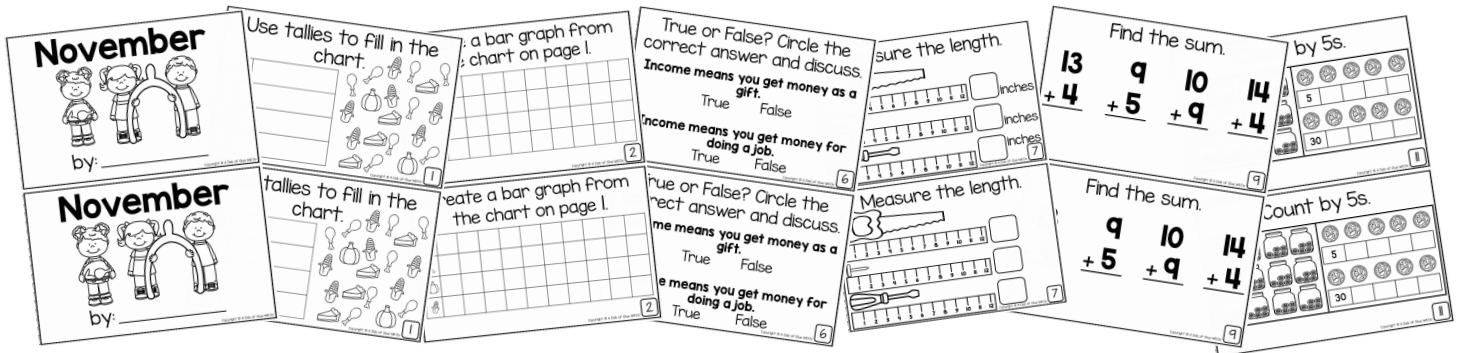
5	10	15	20	25	30
---	----	----	----	----	----

Count by 5s.


5	10	15	20	25	30
---	----	----	----	----	----



QUICK, MATH REVIEW FOR EVERYDAY OF THE MONTH



**GET THE BUNDLE AND GET ONE...
FOR EVERY MONTH**



**plus more journals...
FOR EVERY STANDARD
coming soon**

