


MARCH DAILY math journal



March

by: _____

March

by: _____

Use the graph to answer the questions.

regular? _____
ferify and the duck? _____

1

2

Sort the shapes.


regular = [] [] [] [] [] [] [] []
irregular = [] [] [] [] [] [] [] [] []

3

Draw the shapes.

square	rhombus
rectangle	hexagon
triangle	circle

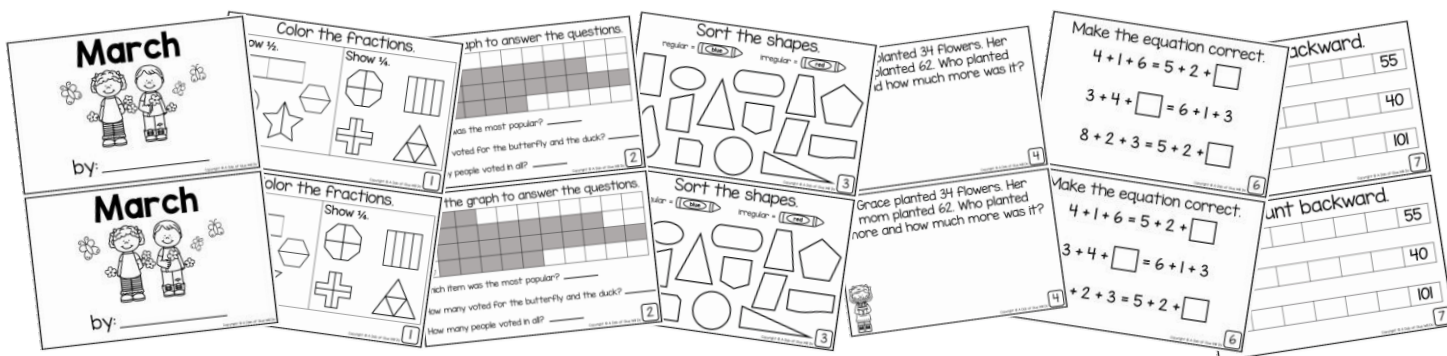
5




Grace planted 34 flowers.
mom planted 62 flowers.
more and how much more

Grace planted 34 flowers.
mom planted 62 flowers.
more and how much more

QUICK, MATH REVIEW FOR EVERYDAY OF THE MONTH



**GET THE BUNDLE AND GET ONE...
FOR EVERY MONTH**



**plus more journals...
FOR EVERY STANDARD
coming soon**

